Comparing
Table of Contents

	Page
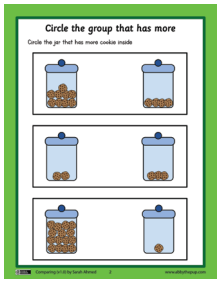 Circle The Picture	2
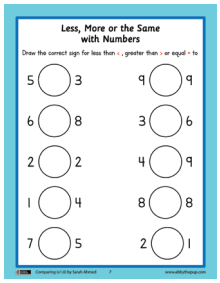 Less, More Or The Same With Numbers	7
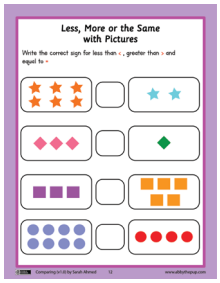 Less, More Or The Same With Pictures	12
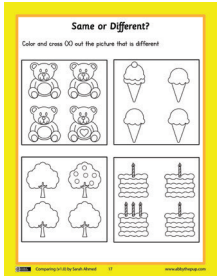 Same or Different?	17
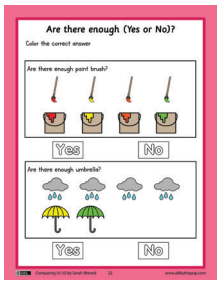 Are There Enough (Yes Or No)?	22

Circle The Picture

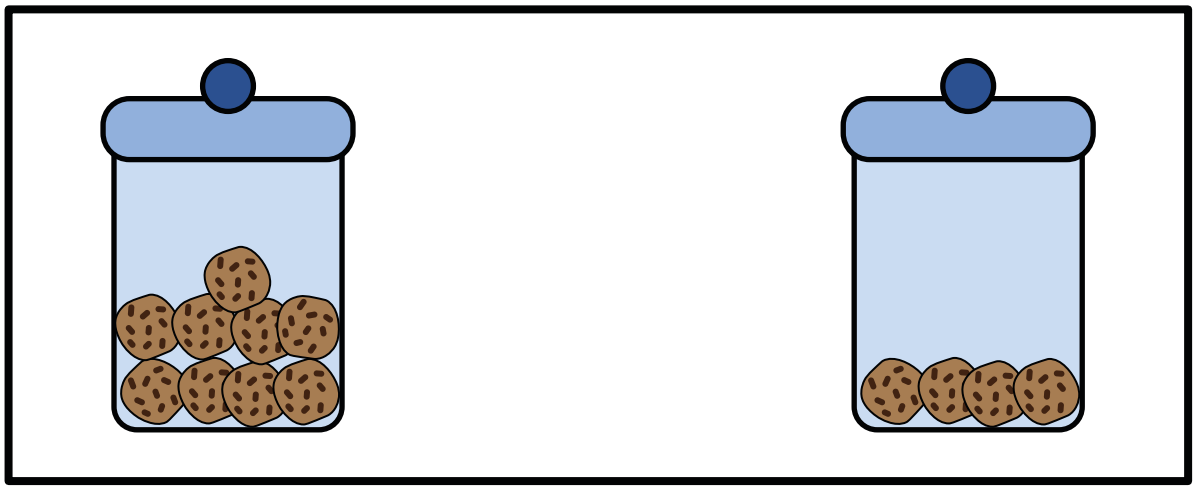

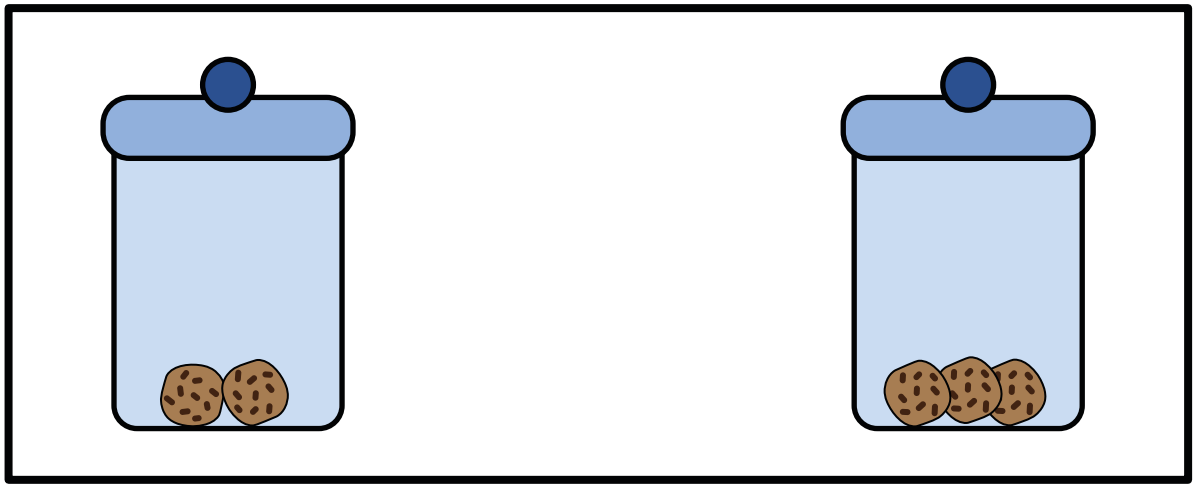

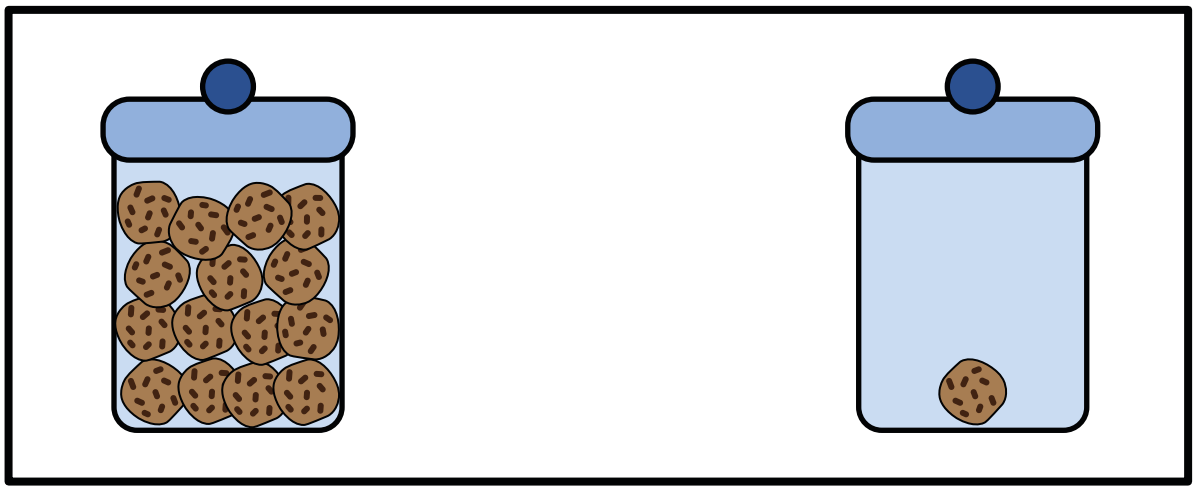

Circle the jar that has more cookies inside

Circle The Picture

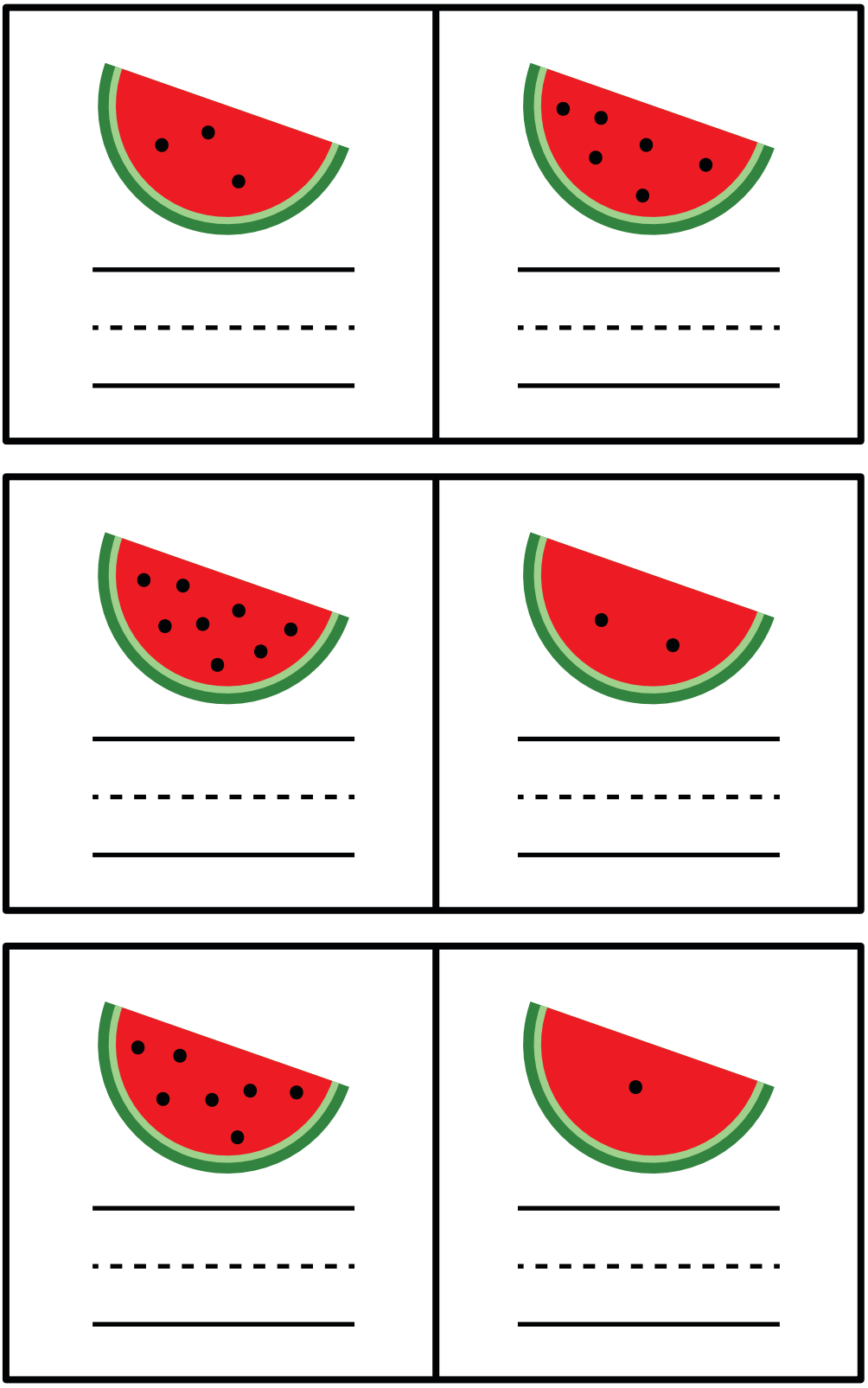

Circle the melon that has more seeds and write the number

Circle The Picture

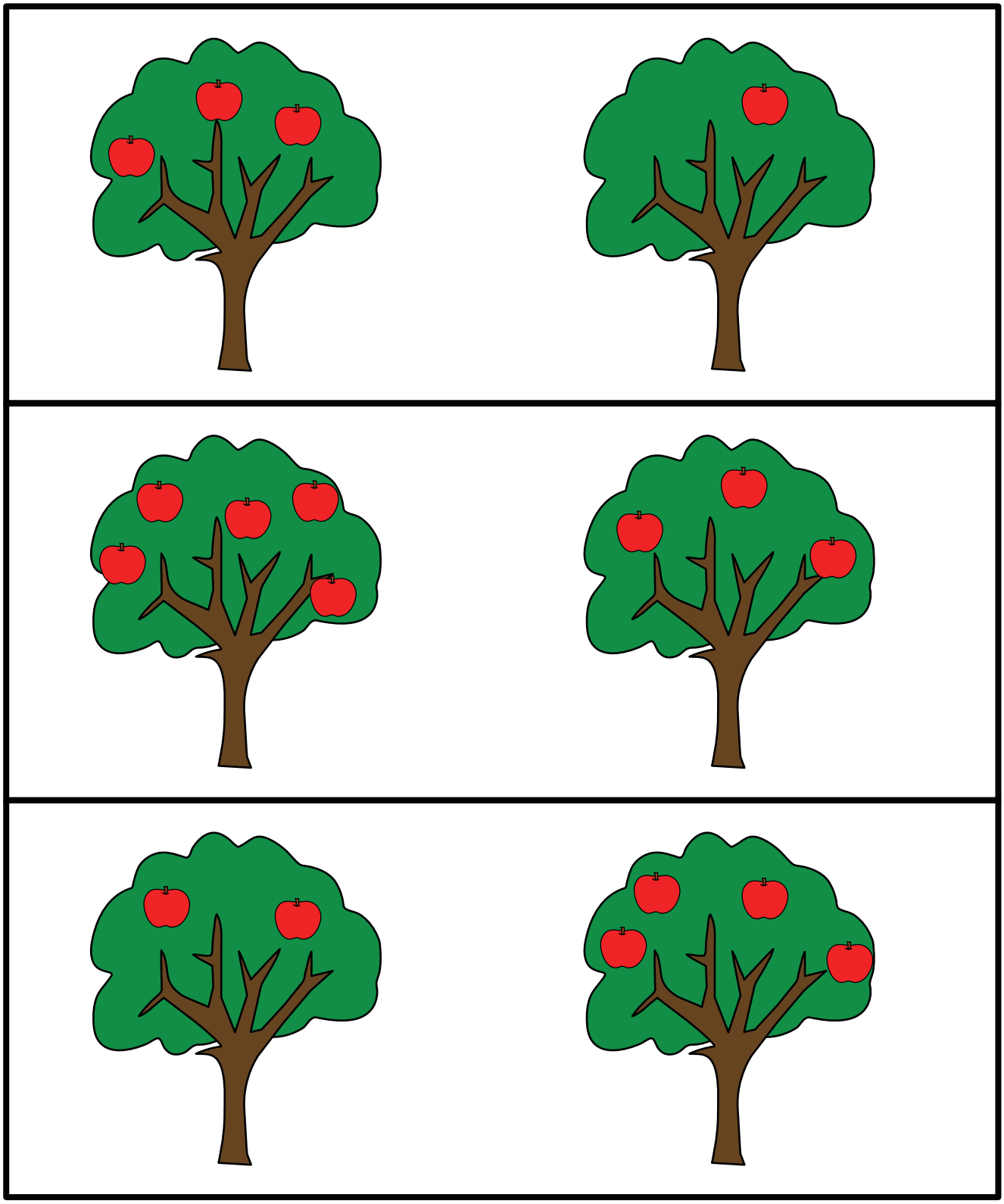

Circle the tree that has more apples

Circle The Picture

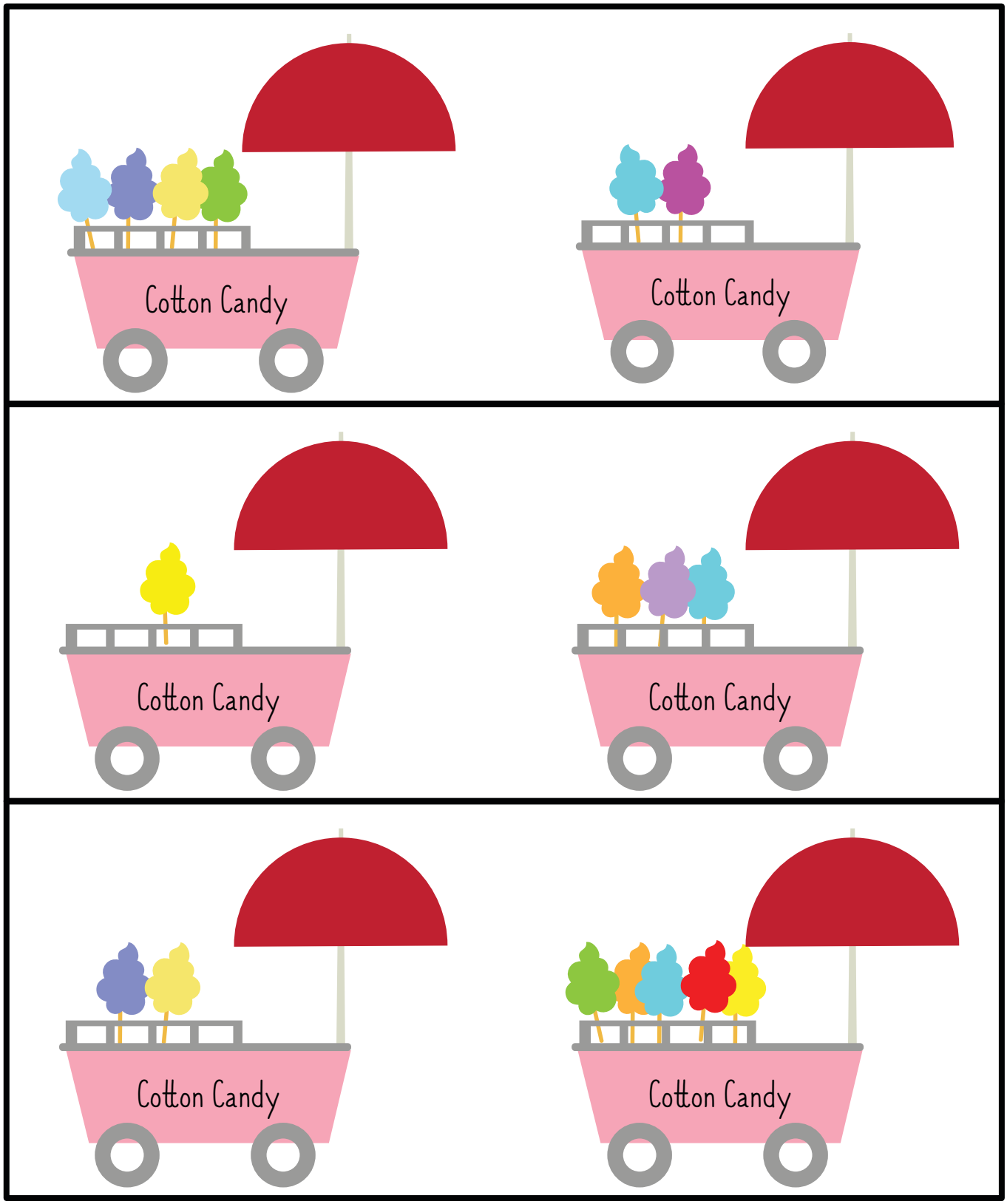

Circle the cart that has more cotton candy

Circle The Picture

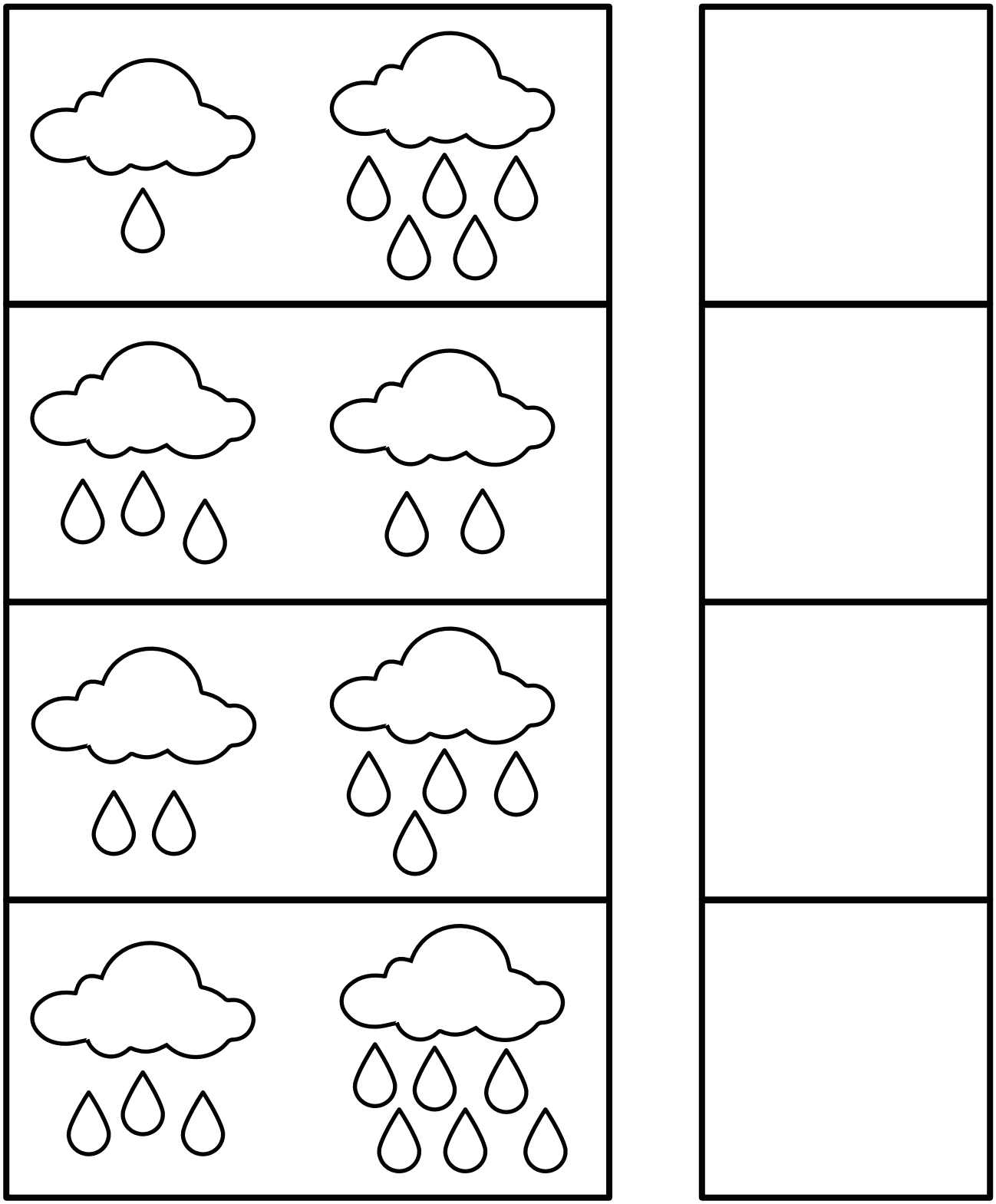

Color and circle the cloud that has more raindrops and write the number in the box

Less, More or the Same with Numbers

Draw the correct sign for less than < , greater than > or equal = to

5 ◯ 3

6 ◯ 8

2 ◯ 2

1 ◯ 4

7 ◯ 5

9 ◯ 9

3 ◯ 6

4 ◯ 9

8 ◯ 8

2 ◯ 1

Less, More or the Same with Numbers

Compare and color the correct sign for less than < , greater than > and equal to =

5 is < > = than 8

3 is < > = to 3

8 is < > = than 4

7 is < > = than 9

Less, More or the Same with Numbers

Write the correct sign for less than < , greater than > and equal to =

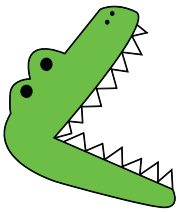

Less than

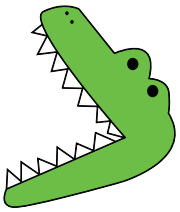

Greater than

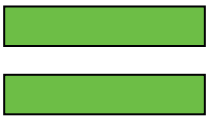

Equal to

5 ☐ 3

8 ☐ 9

2 ☐ 8

7 ☐ 7

9 ☐ 5

6 ☐ 6

Less, More or the Same with Numbers

Write the correct sign for less than < , greater than > and equal to =

< > =

3		3	8		5
4		2	6		2
9		10	6		6
7		2	5		9
5		4	2		1

Less, More or the Same with Numbers

Write and color the correct sign for less than < , greater than > and equal to =

9 is ☐ than 6

5 is ☐ than 8

2 is ☐ than 1

6 is ☐ to 6

8 is ☐ than 7

3 is ☐ than 1

Less, More or the Same with Pictures

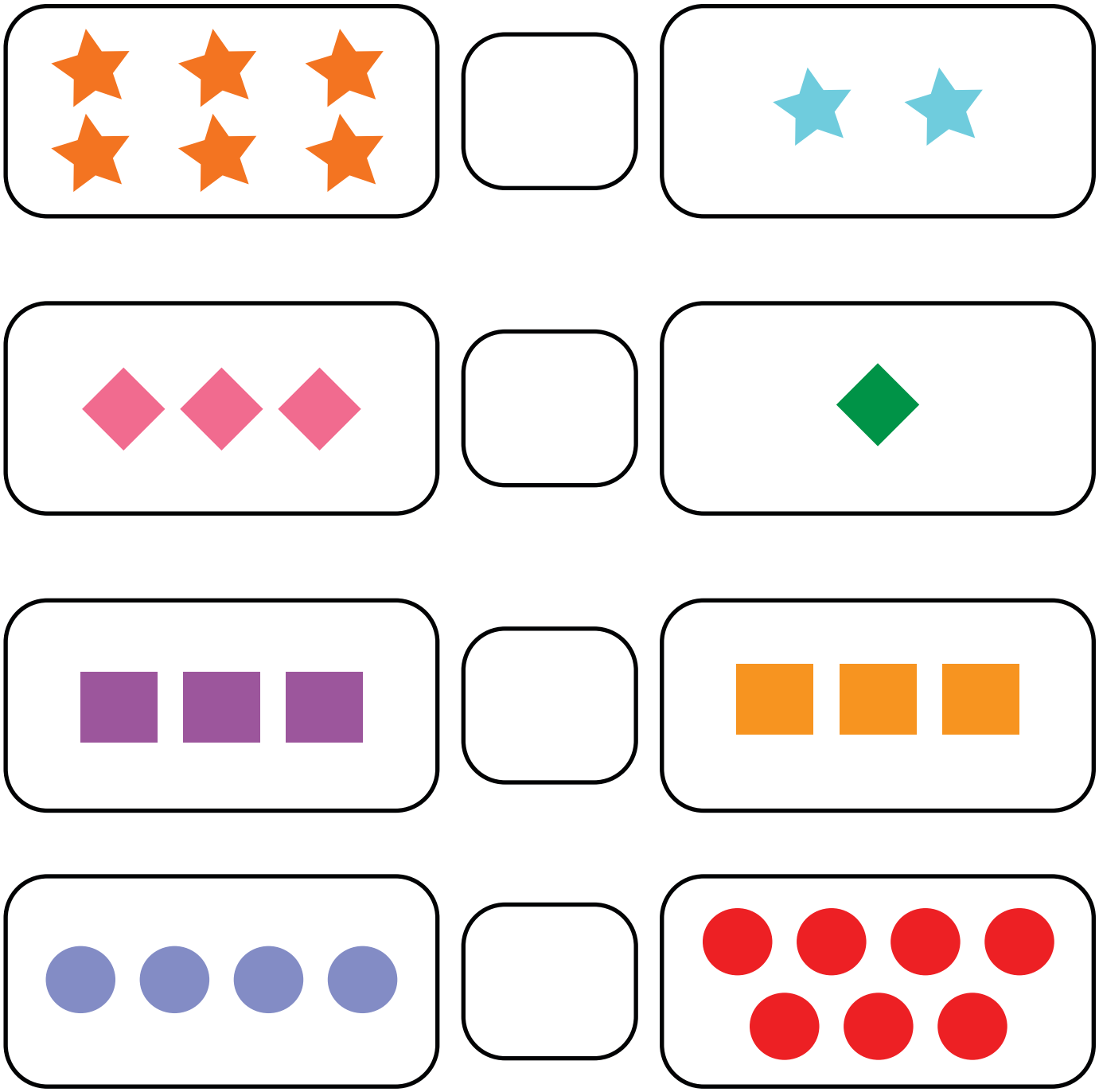

Write the correct sign for less than < , greater than > and equal to =

Less, More or the Same with Pictures

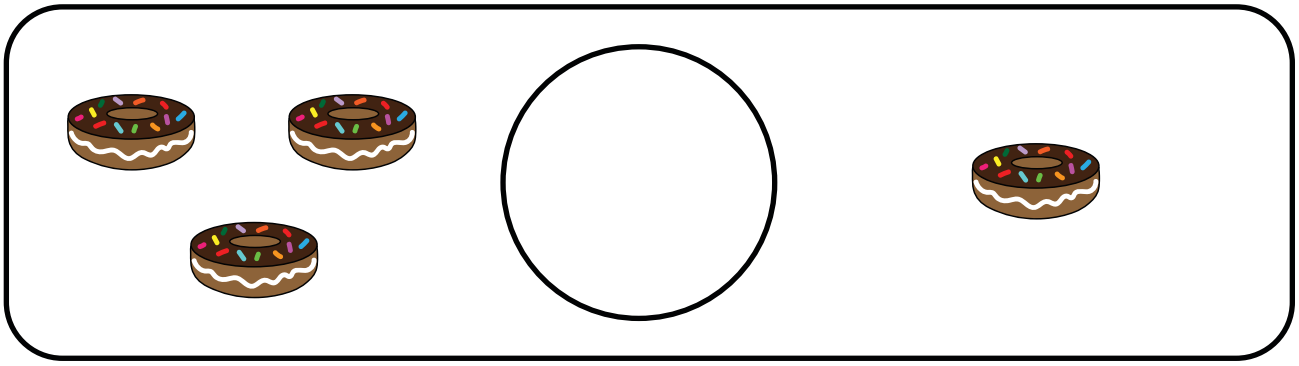

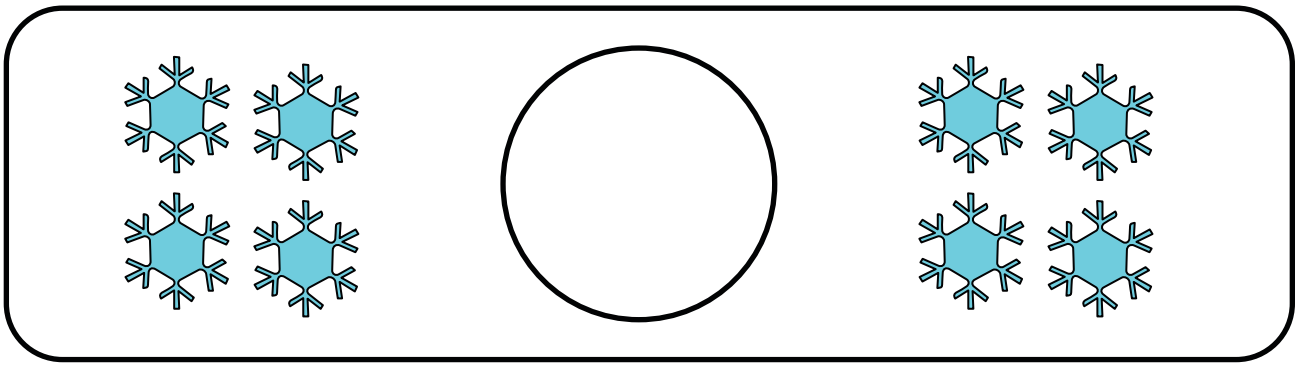

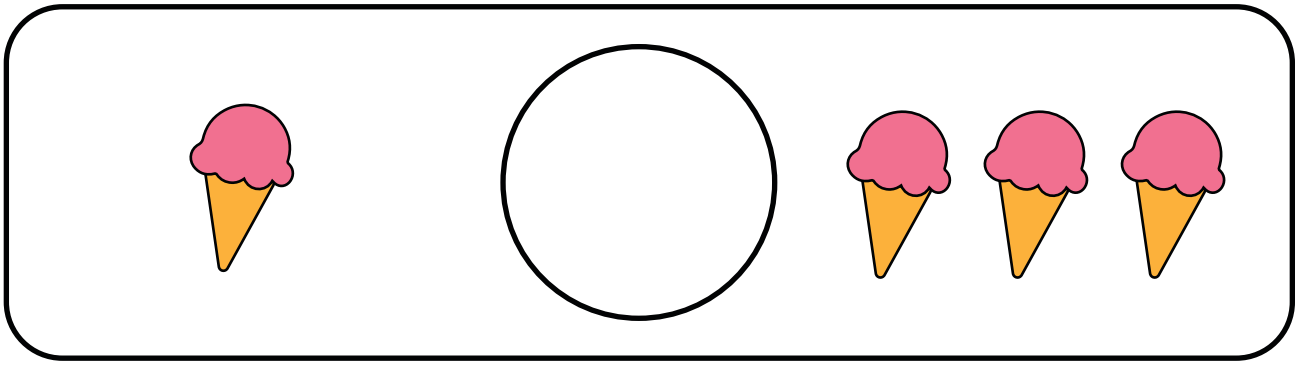

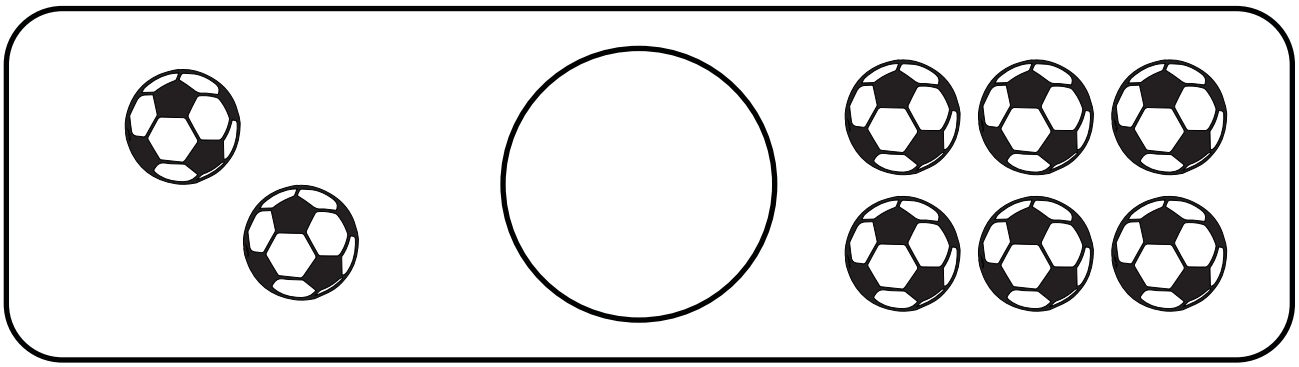

Write the correct sign for less than < , greater than > and equal to =

Less, More or the Same with Pictures

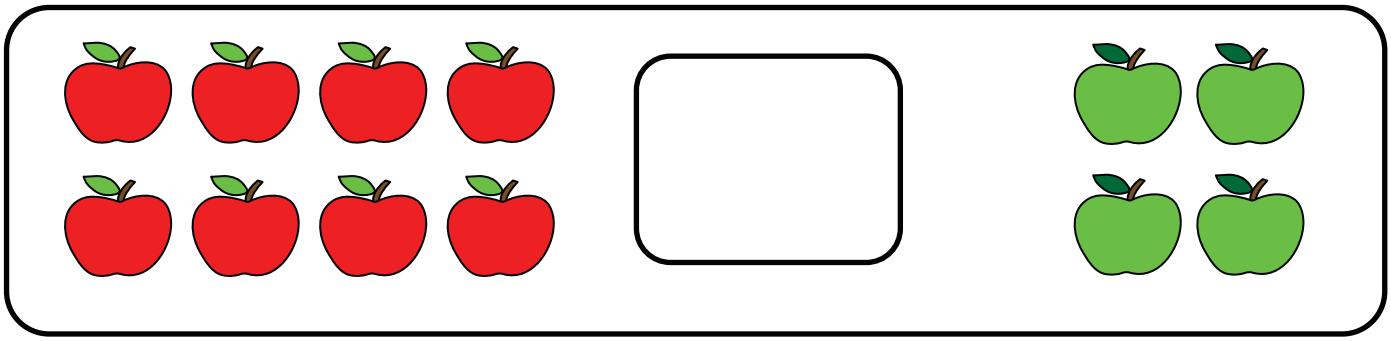

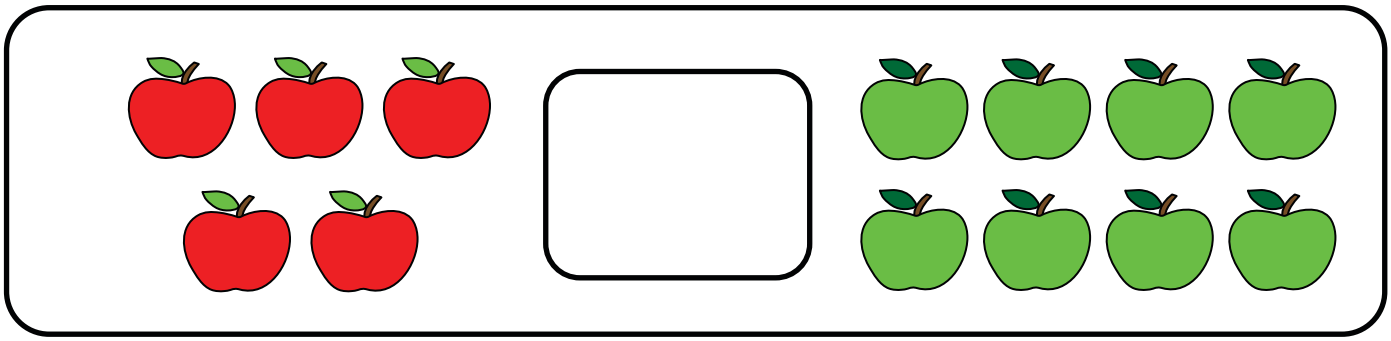

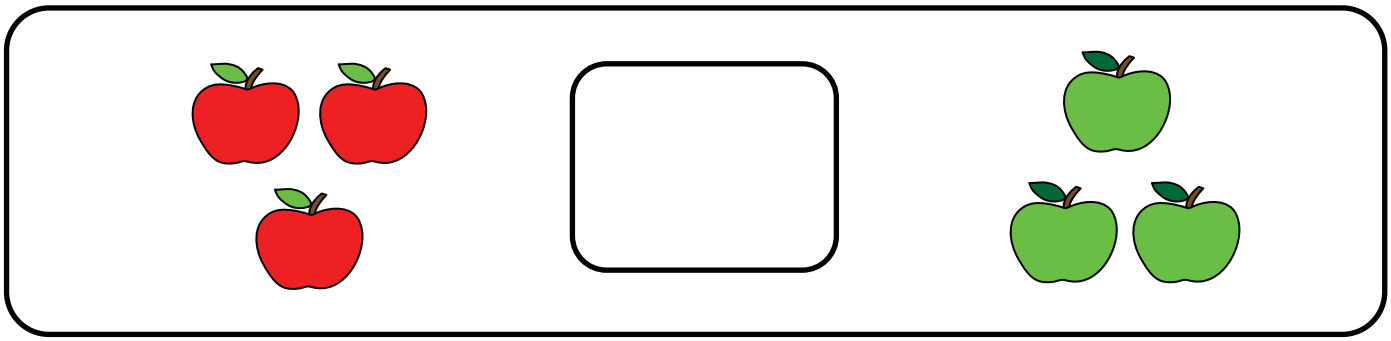

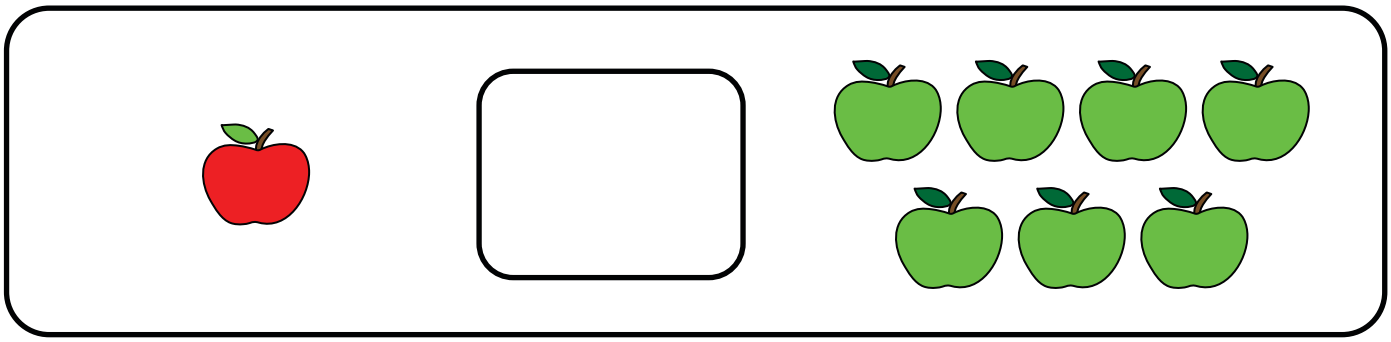

Write the correct sign for less than < , greater than > and equal to =

Less, More or the Same with Pictures

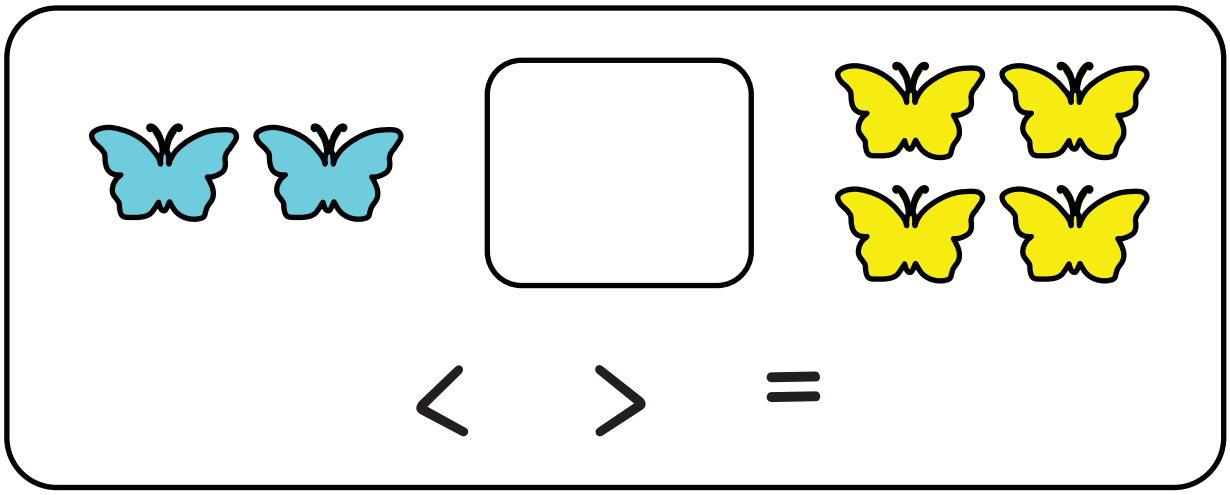

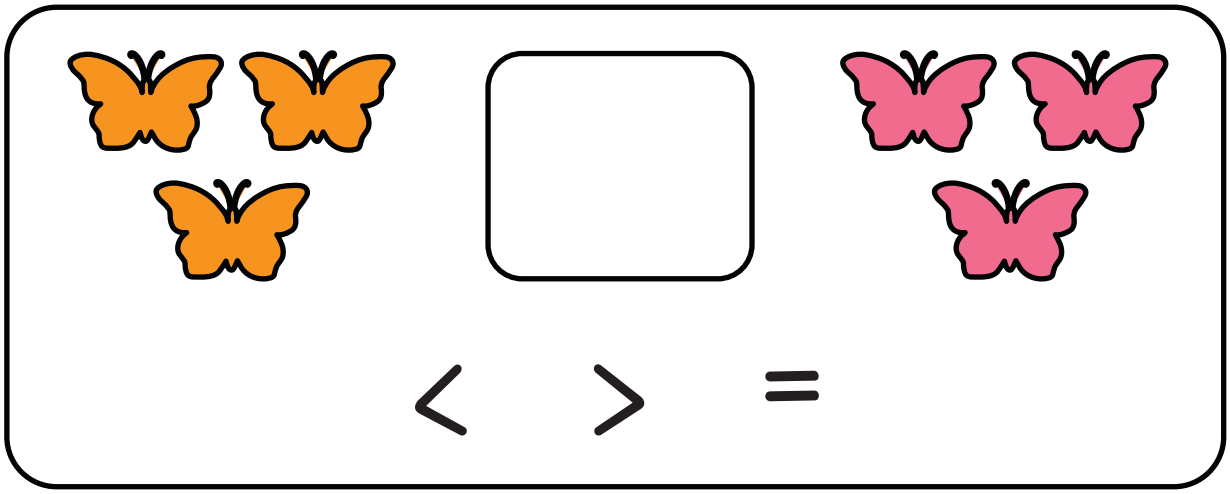

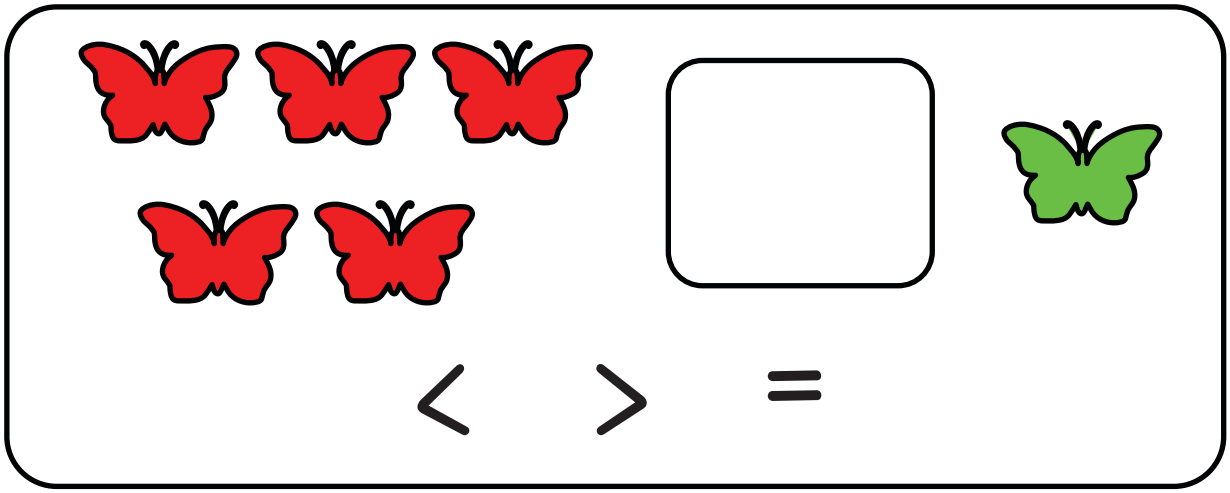

Write and circle the correct sign for less than < , greater than >, equal to =

Less, More or the Same with Pictures

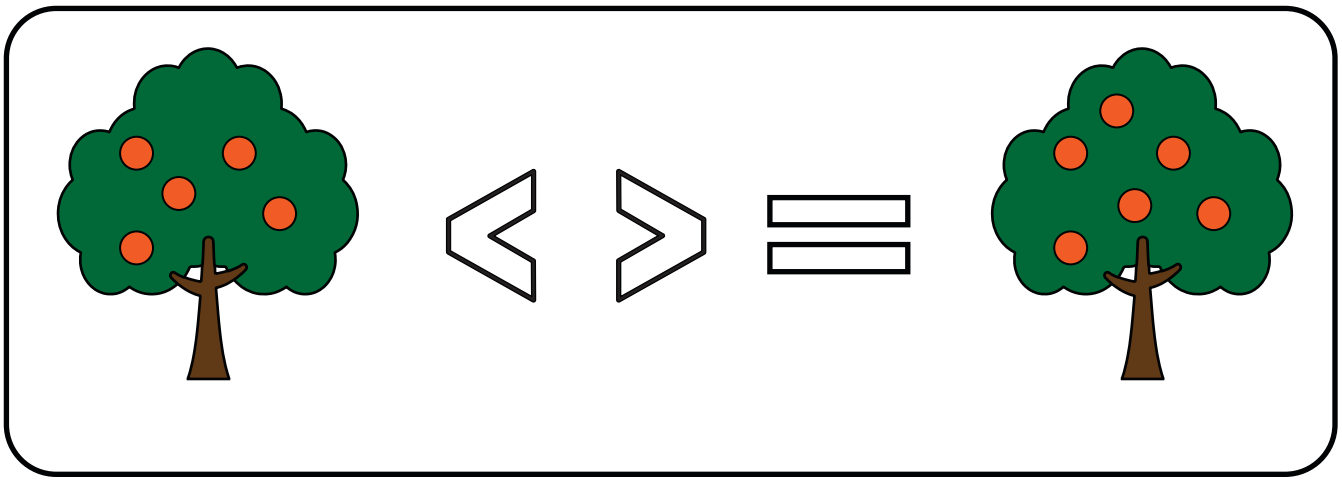

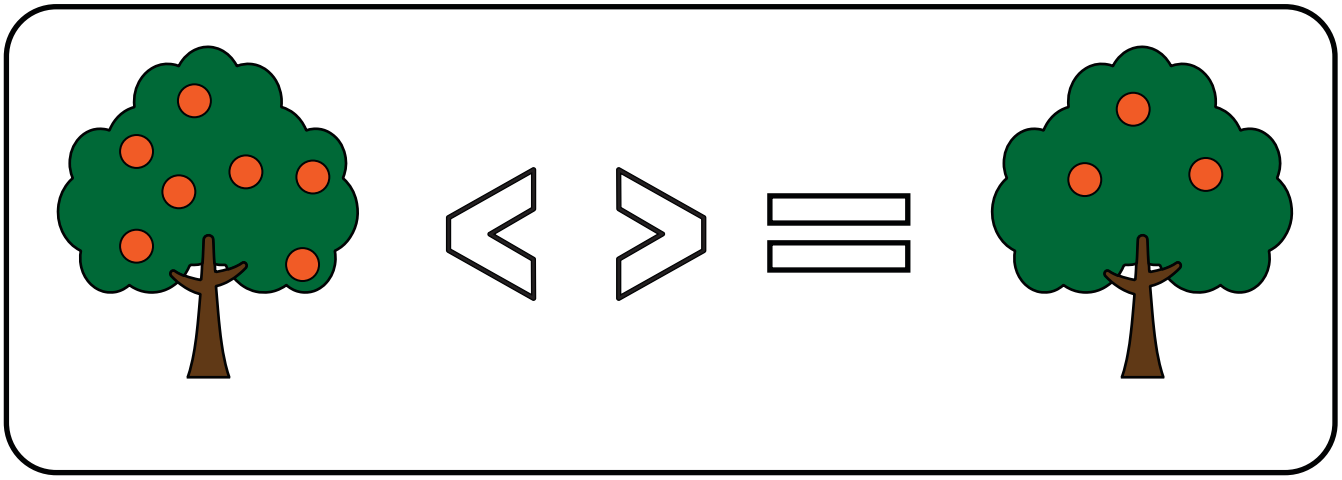

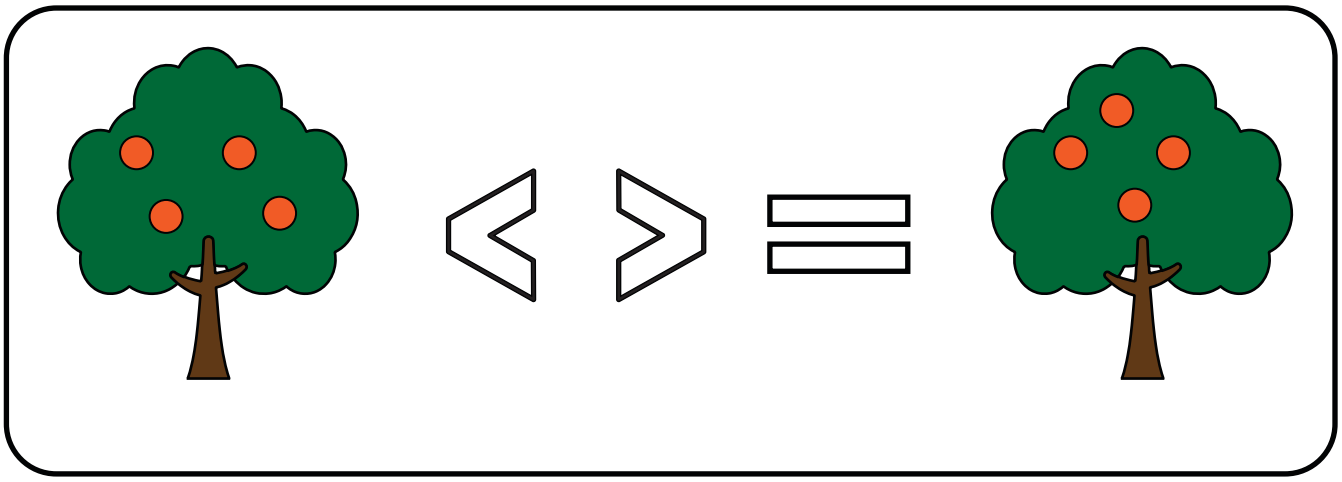

Color the correct sign for less than < , greater than > and equal to =

Same or Different?

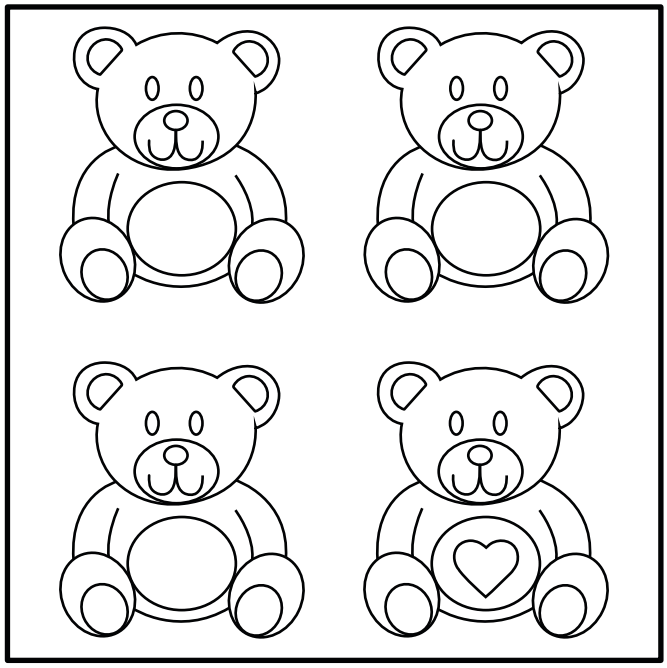

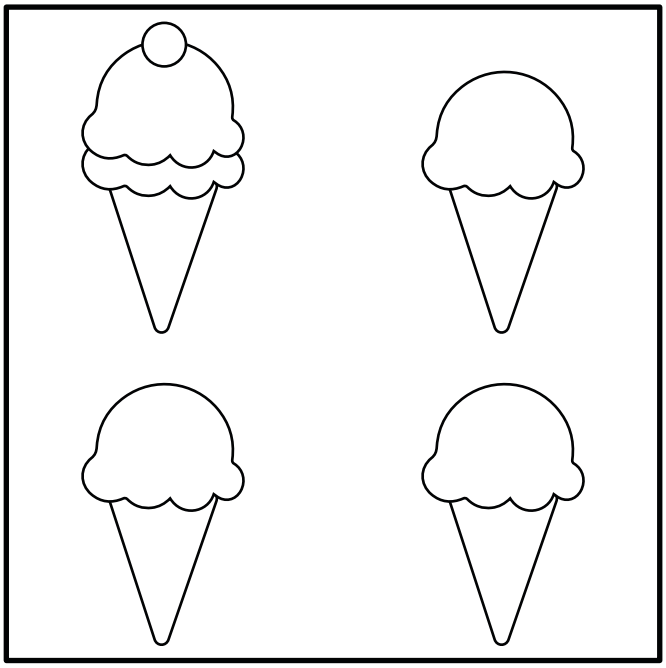

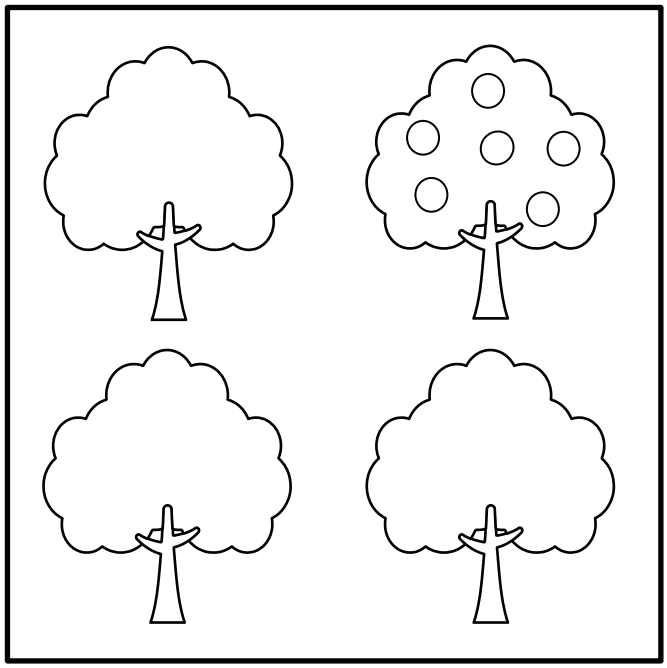

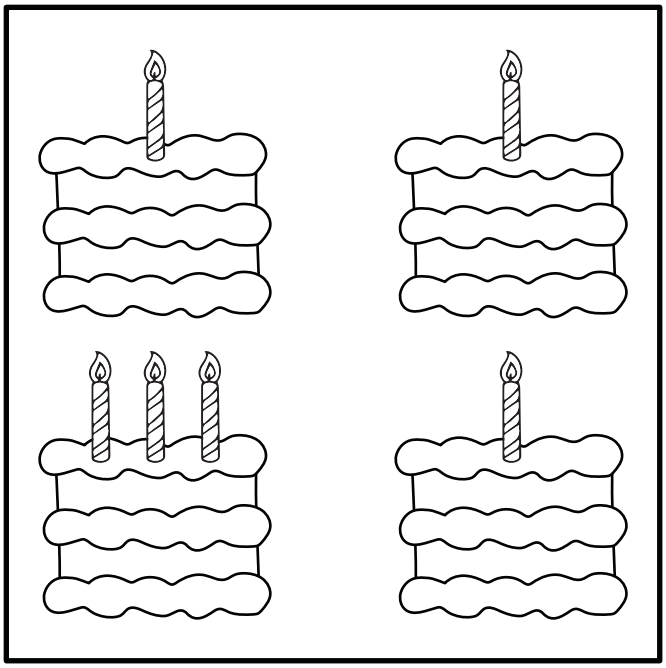

Cross out the Picture that is Different

Same or Different?

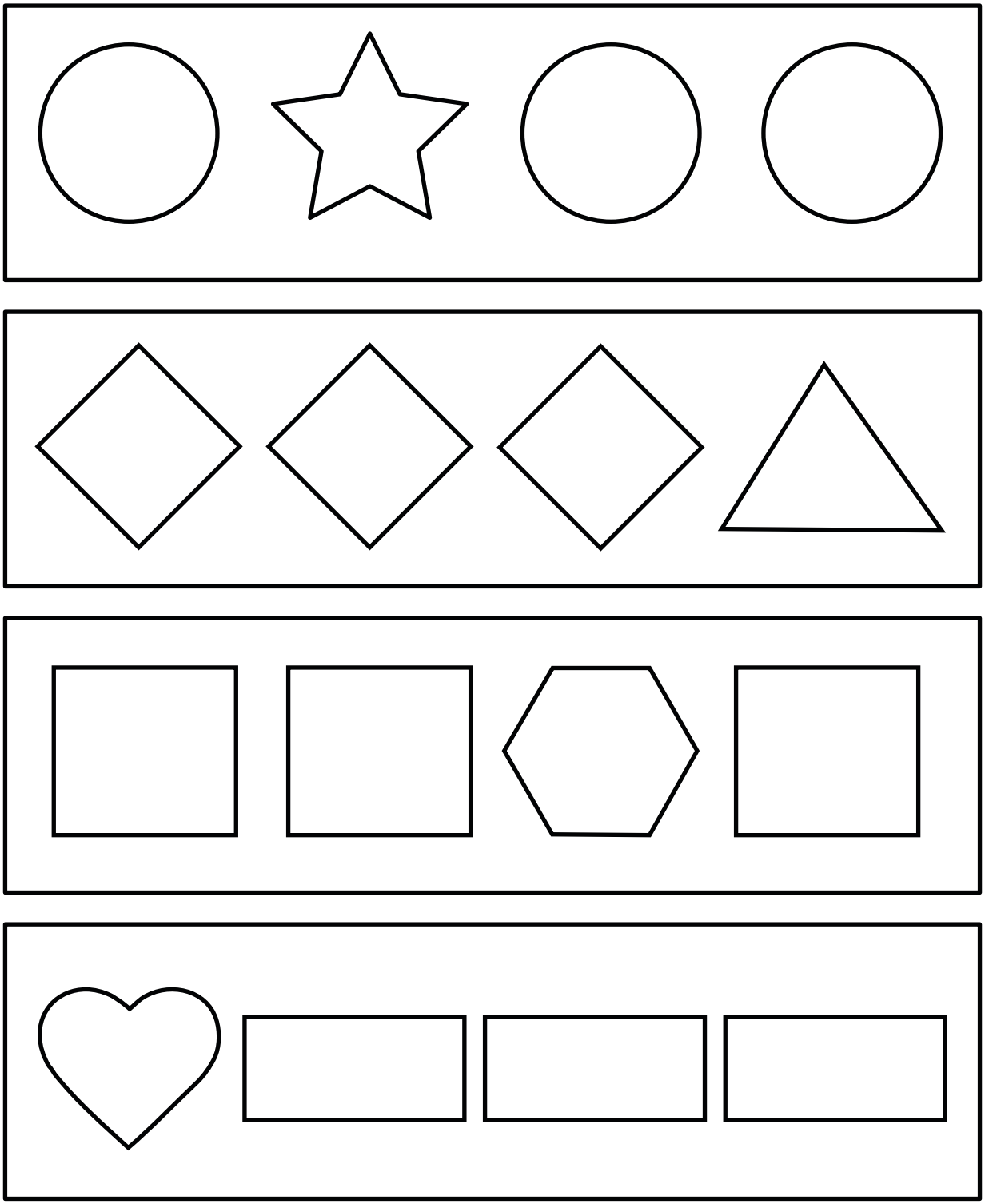

Color the picture that is different

Same or Different?

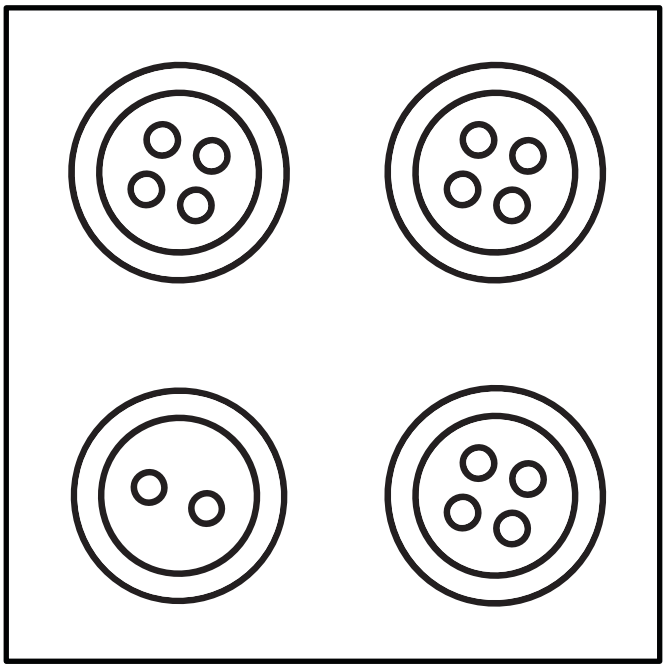

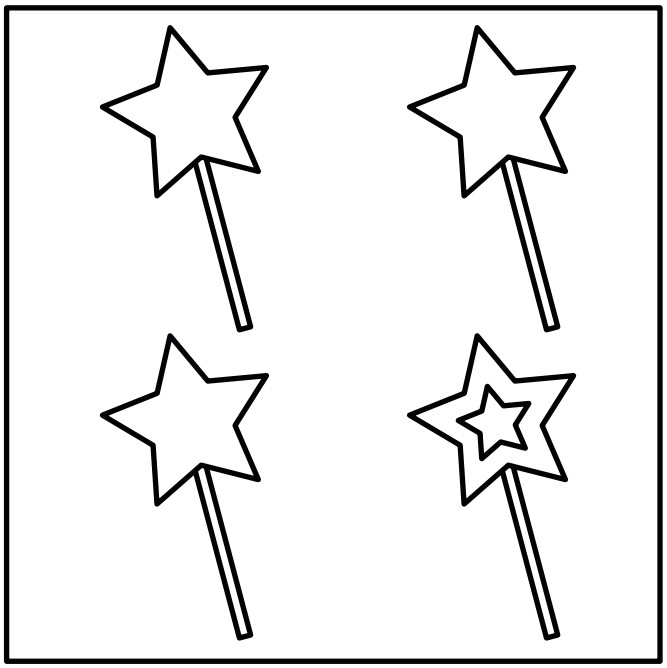

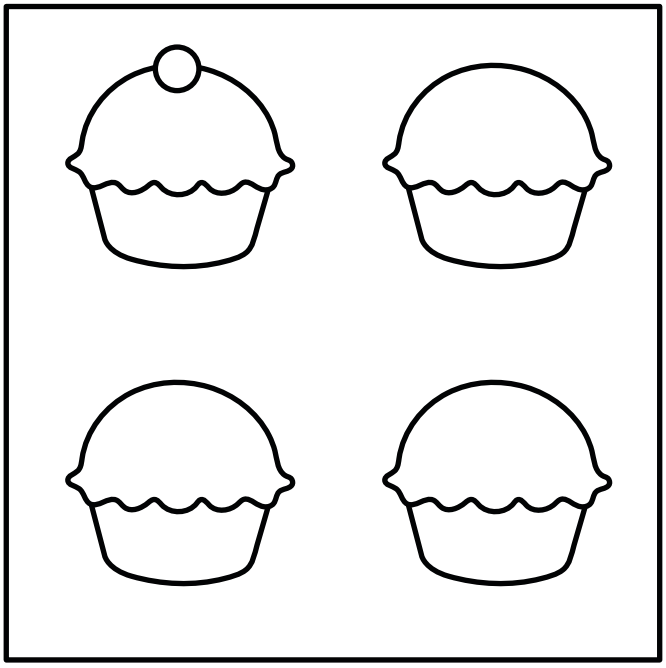

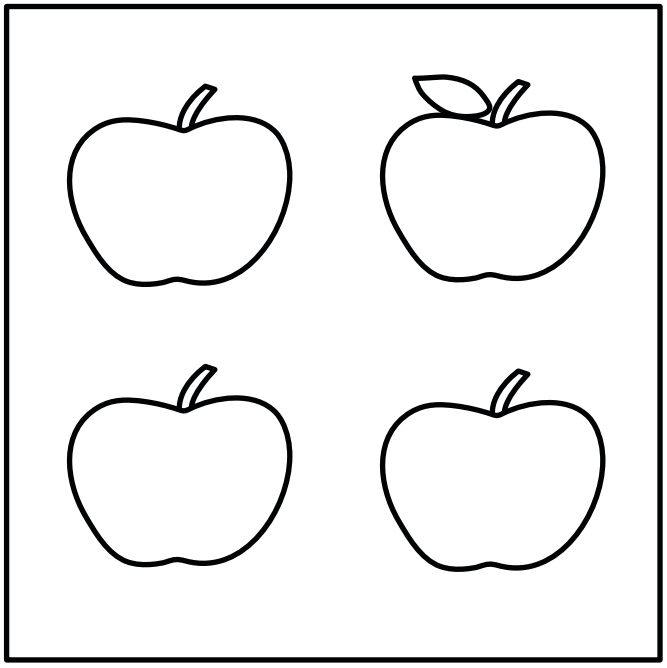

Color the picture that is different

Same or Different?

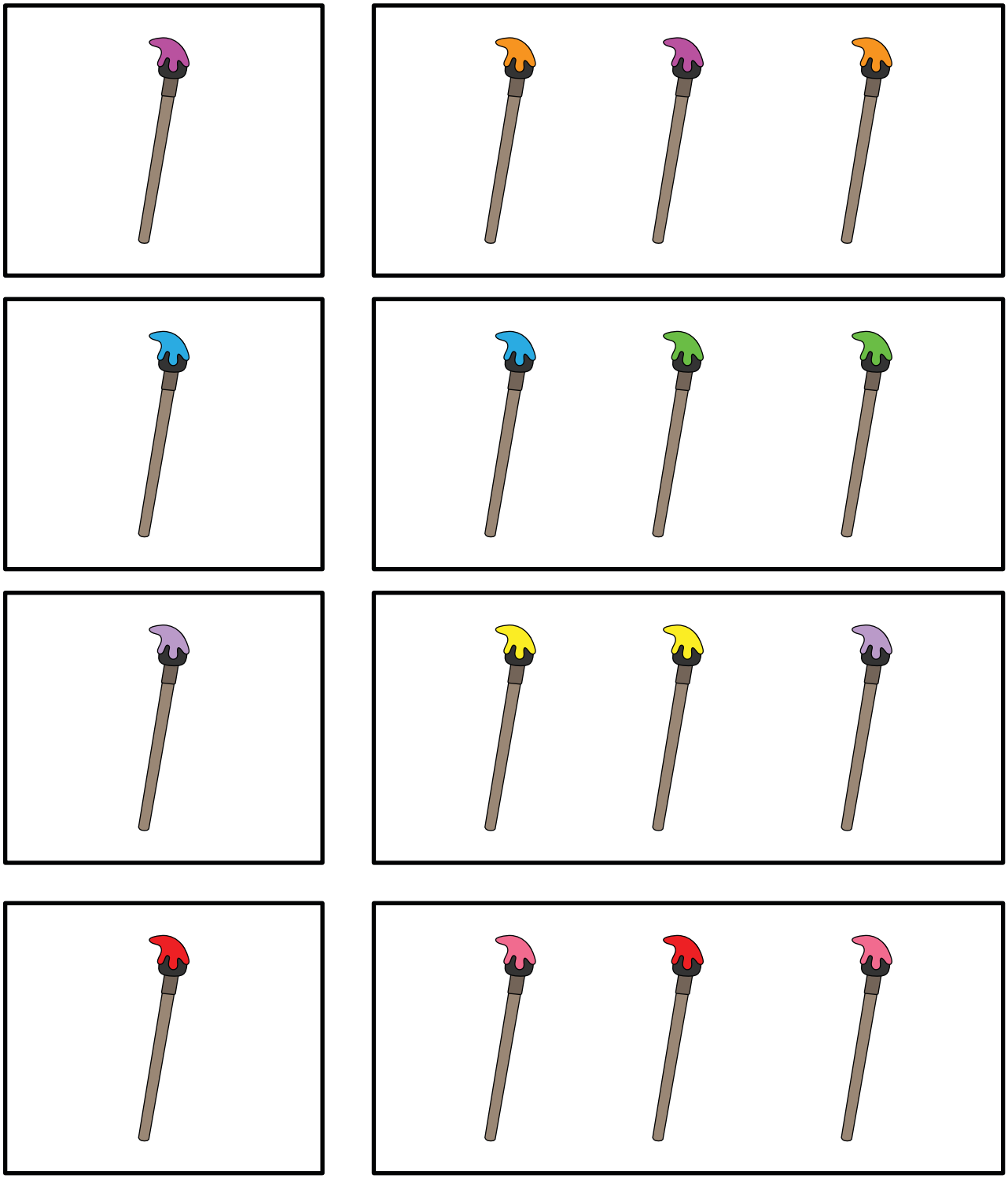

Look at the picture on the left and circle the picture that is the same on the right

Same or Different?

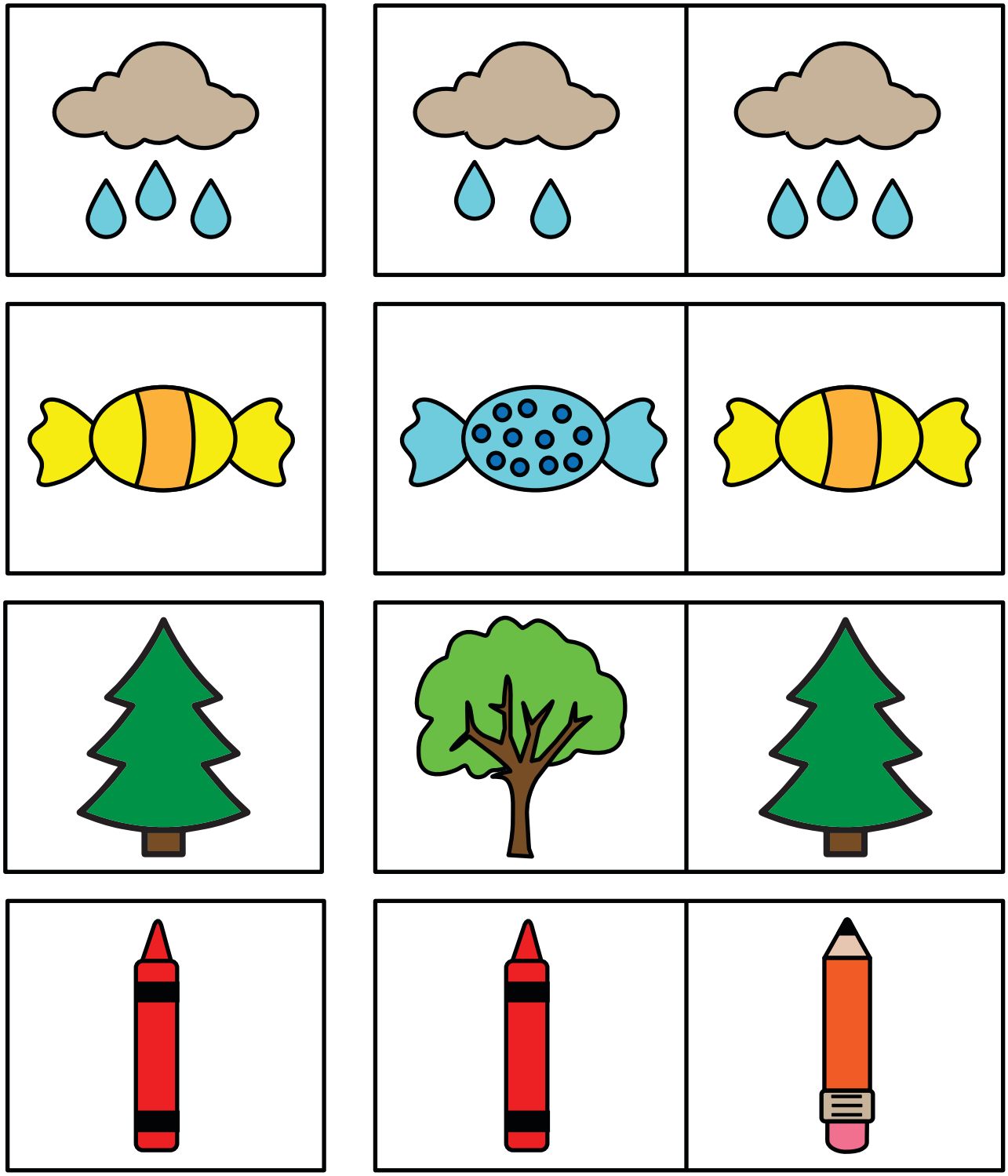

Look at the picture on the left and cross out the picture on the right that is different

Are there enough (Yes or No)?

Circle the correct answer

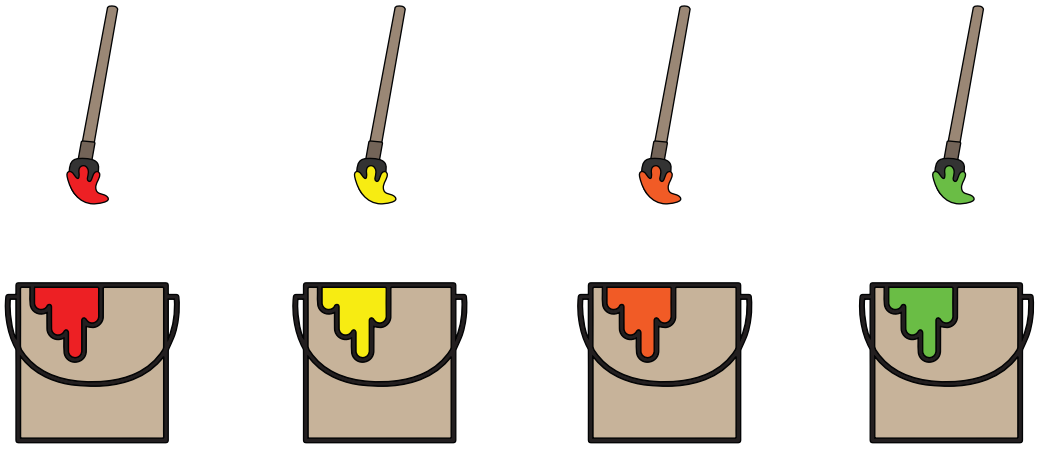

Are there enough paint brushes?

Yes No

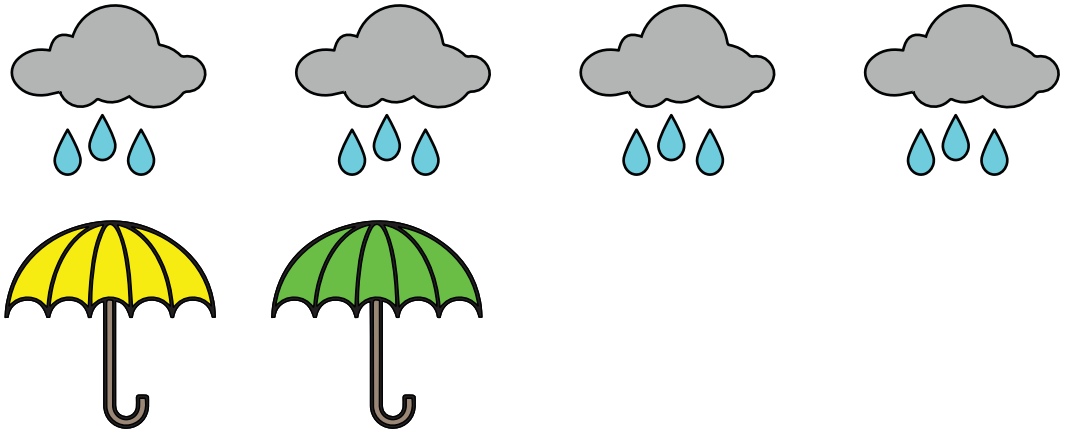

Are there enough umbrellas?

Yes No

Are there enough (Yes or No)?

Circle the correct answer

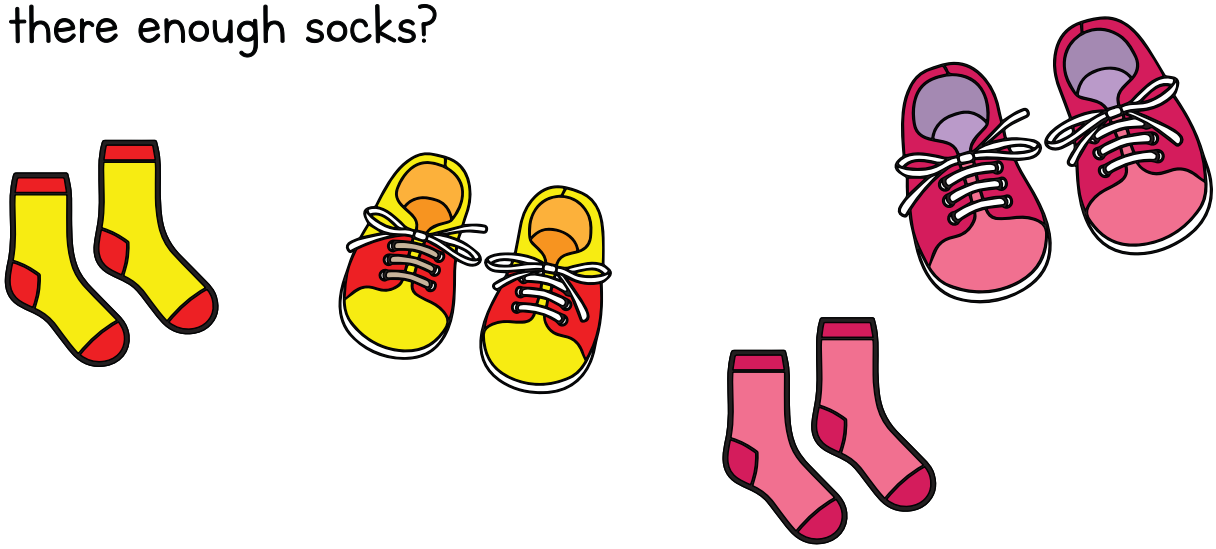

Are there enough socks?

Yes No

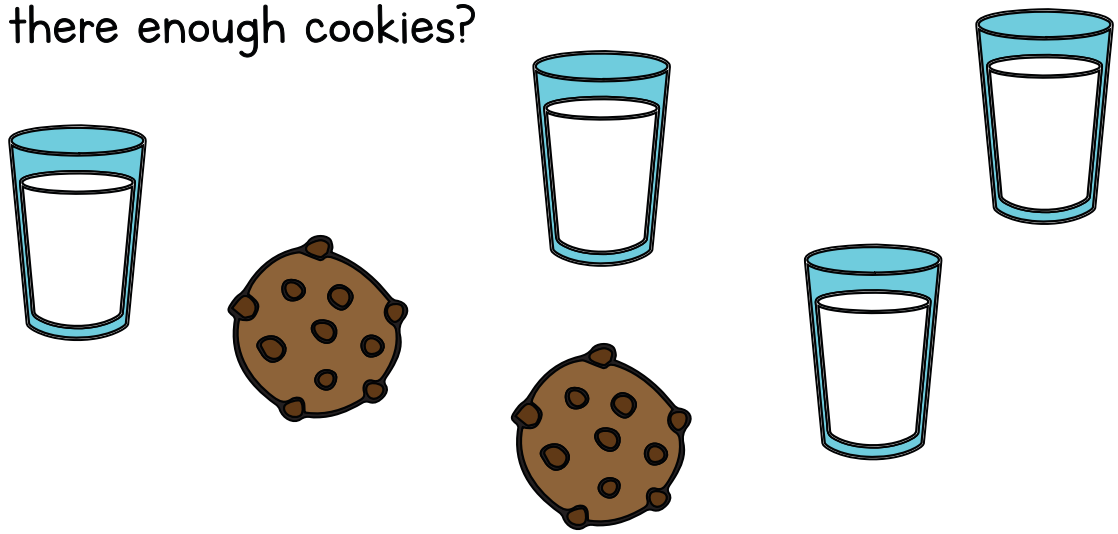

Are there enough cookies?

Yes No

Are there enough (Yes or No)?

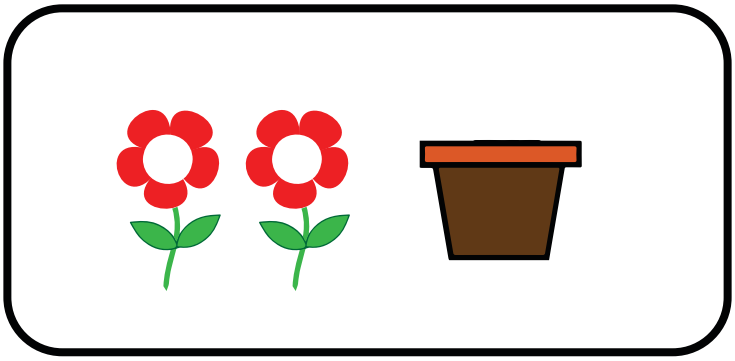

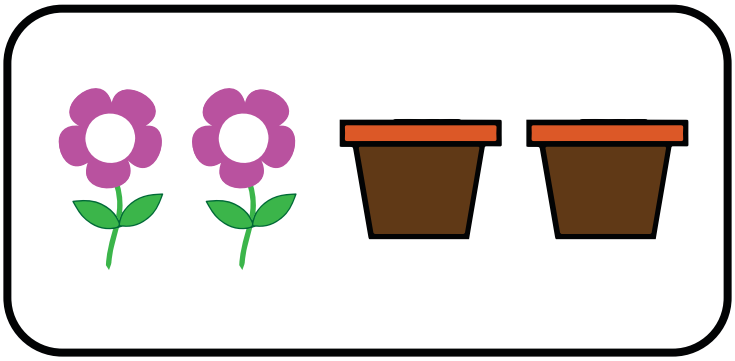

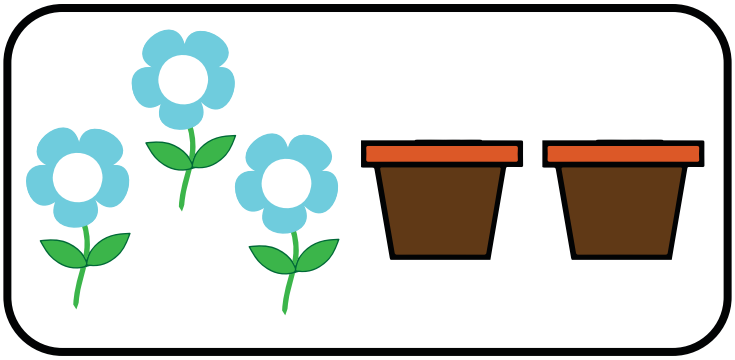

Tick ✔ the correct answer inside the box

Are there enough flower pots? | Yes | No |

Are there enough (Yes or No)?

Circle the correct answer

Are there enough nests for the birds?

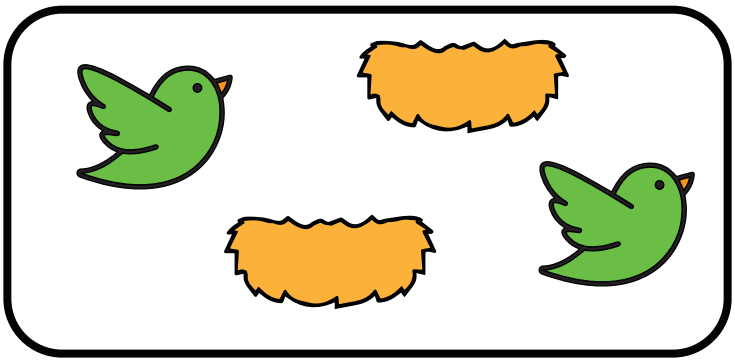

Yes No

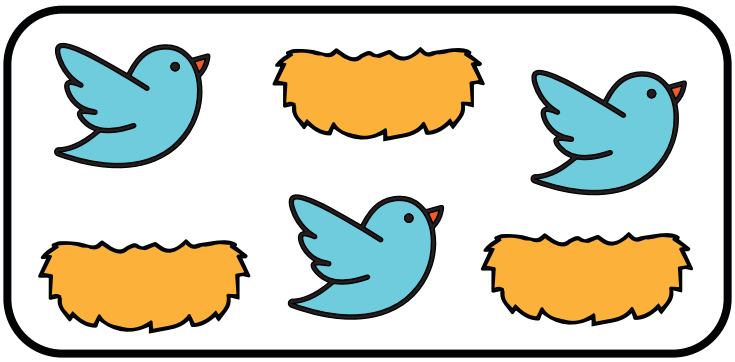

Yes No

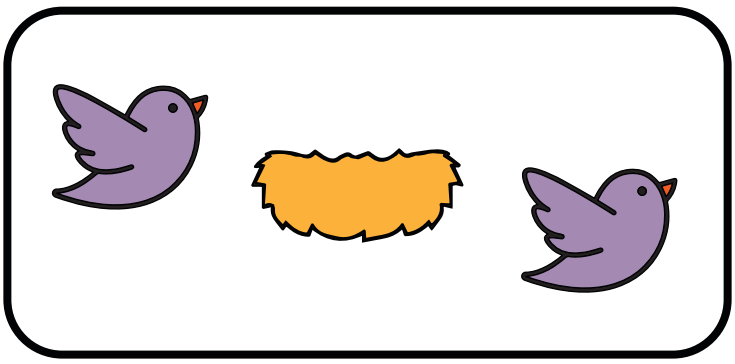

Yes No

Are there enough (Yes or No)?

Circle the correct answer

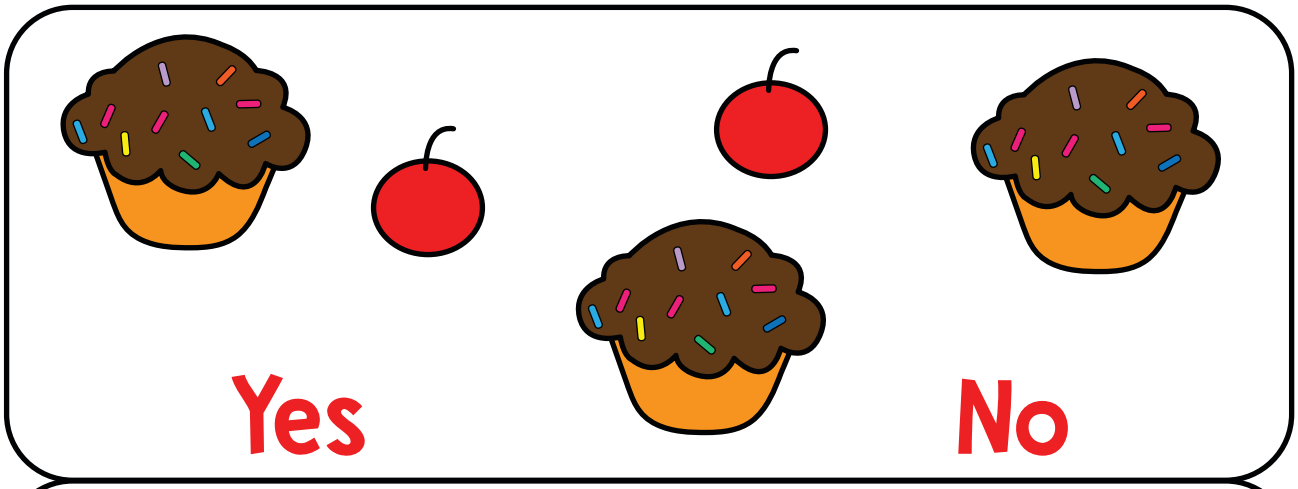

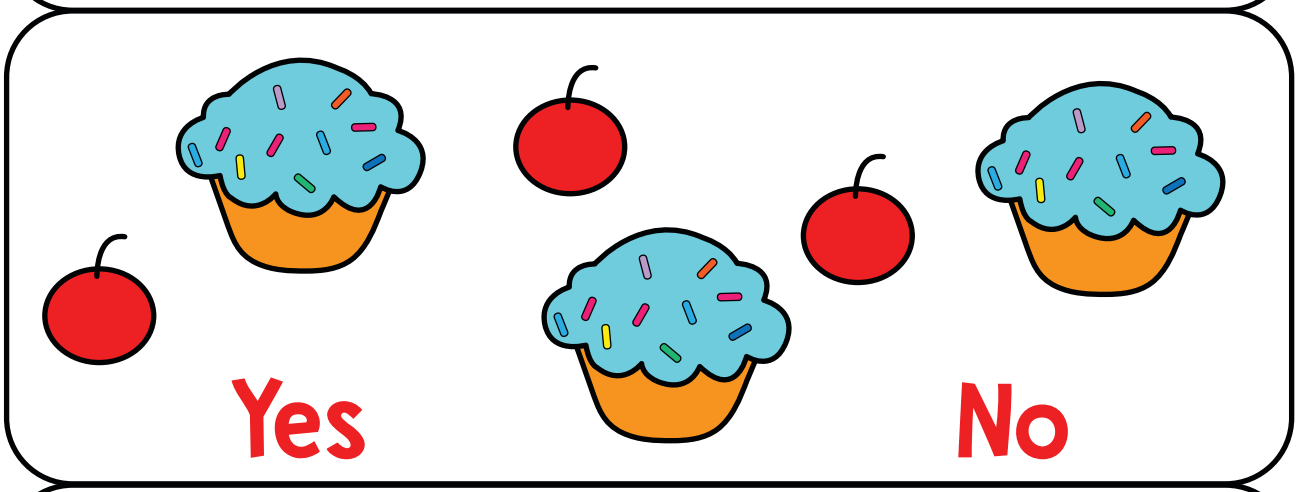

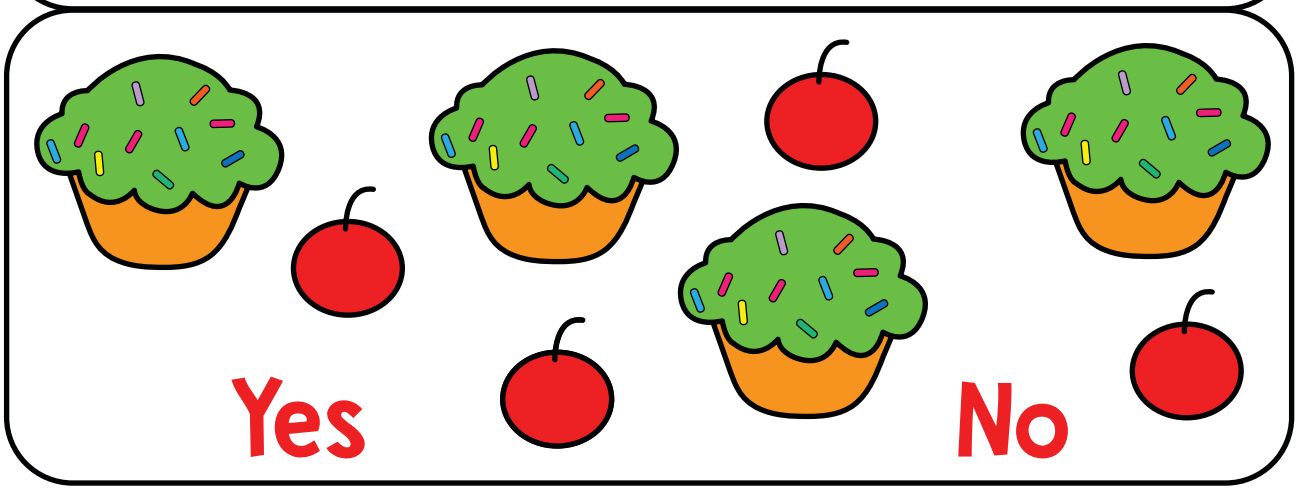

Are there enough cherries for the cupcakes?